Werkboekje Tafels

Naam:.....

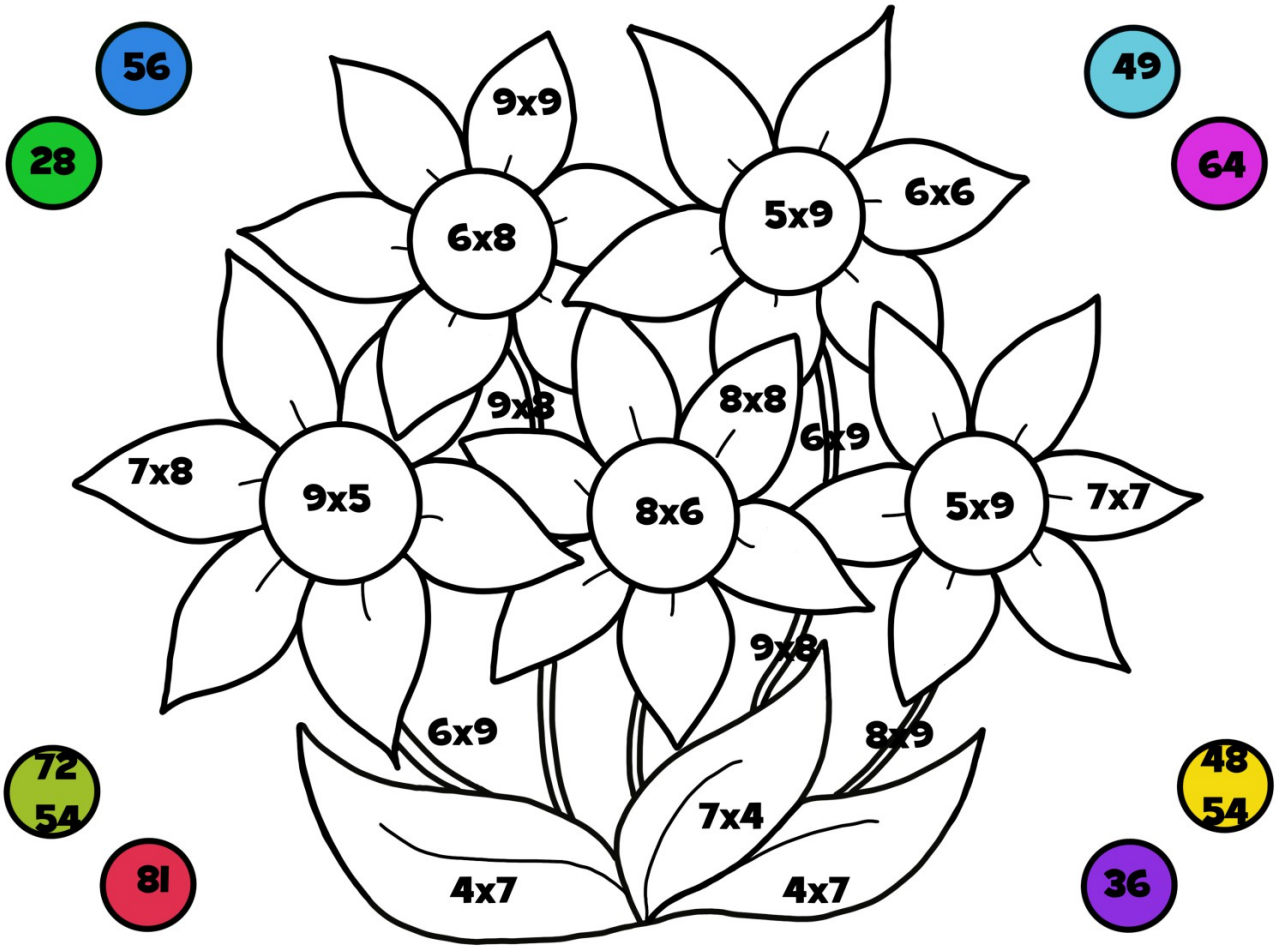

digipuzzle.net

GAMEPIN

9502

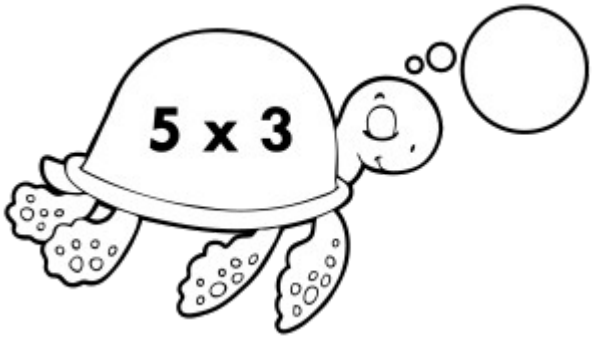

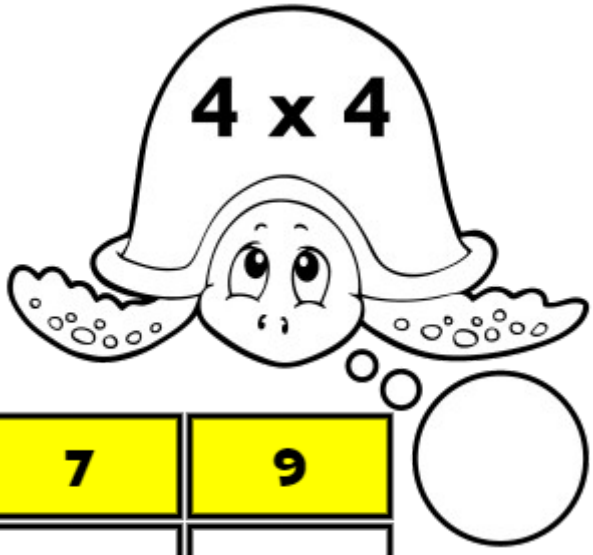

Tafel tabellen:

x	5	4	8
3			
7			
2			
10			

x	3	7	9
8			
4			
10			
6			

digipuzzle.net
GAMEPIN
6017

Tafeldoolhof:

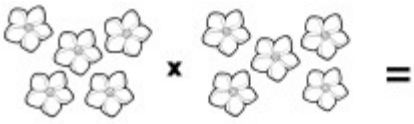

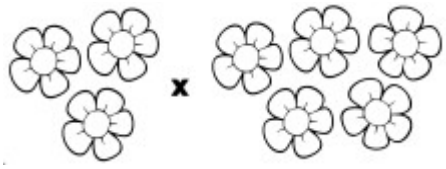

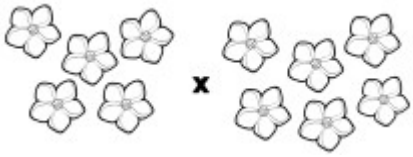

Start linksboven en kleur elke keer het getal welke voorkomt in de tafel van 7.
Je mag niet schuin springen.

70	4	6	32	66	33	53	12	68
7	1	39	37	54	66	46	67	61
14	25	69	6	6	18	56	35	7
35	33	55	14	63	70	28	31	63
21	66	4	35	68	31	32	51	14
42	56	7	49	20	8	38	51	21

digipuzzle.net
GAMEPIN
9408

Tafel Mozaïek:

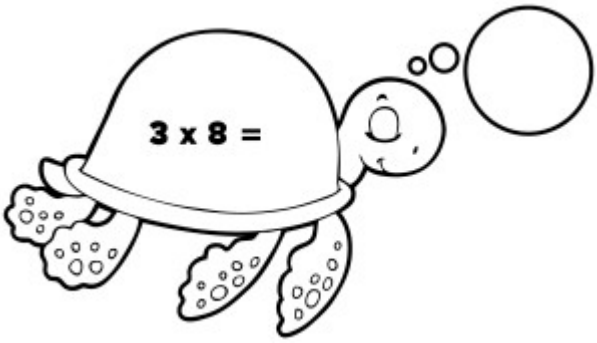

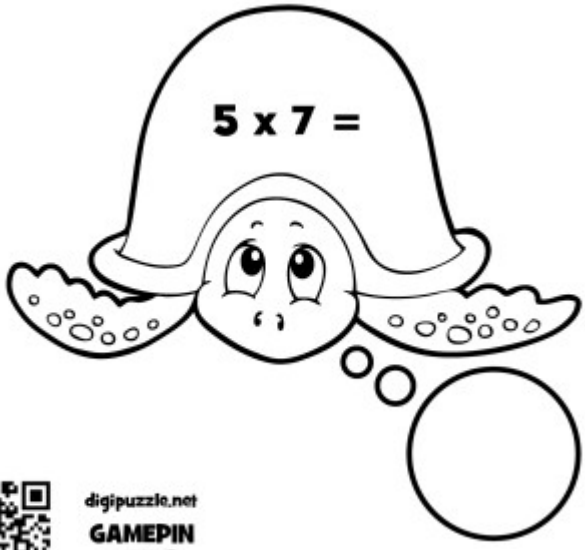

70	70	36	32	32	36	32	36	70	72
72	32	36	36	36	36	36	32	32	70
32	32	16	16	36	32	16	60	36	36
32	36	60	9	36	36	80	60	36	36
32	64	18	64	9	9	18	18	18	36
18	9	18	18	18	64	64	18	9	18
64	64	9	18	64	64	18	9	64	18
72	18	18	9	9	80	80	64	64	70
70	72	18	64	18	64	18	18	72	72
72	72	72	70	70	70	70	70	70	72

	8x9	10x7
	4x8	4x9
	3x6	8x8
	2x8	10x6
	10x8	1x9

digipuzzle.net
GAMEPIN
1153

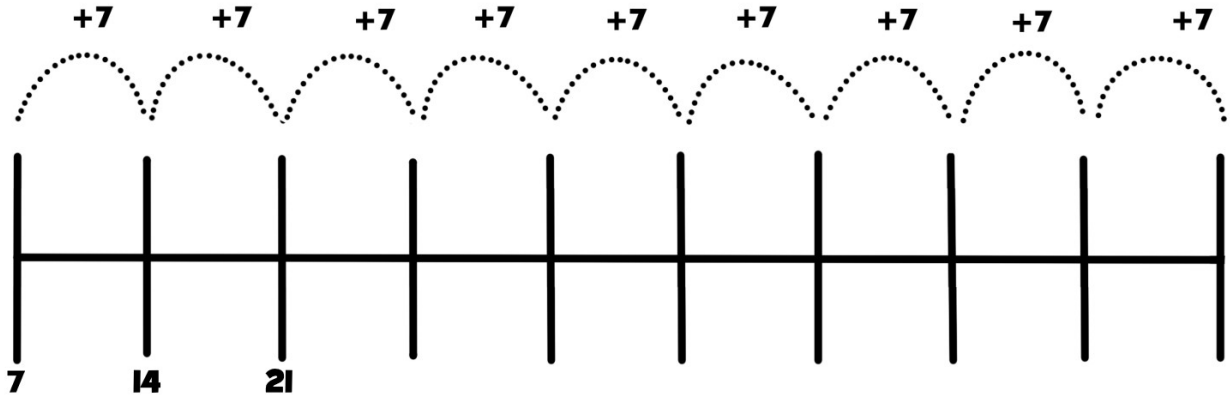

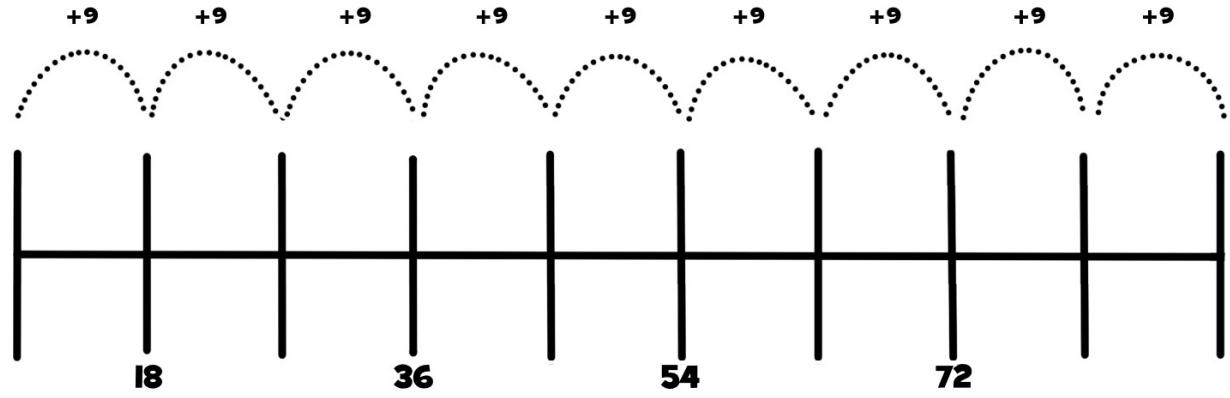

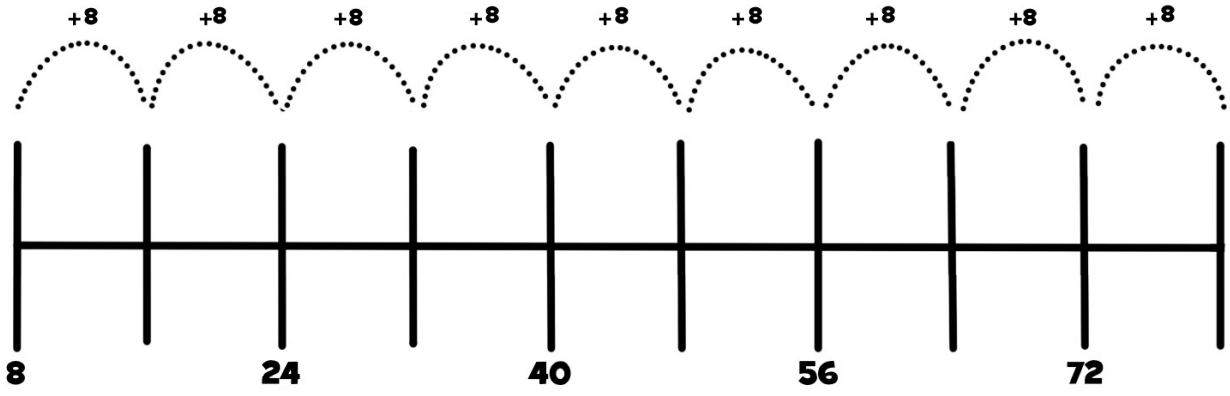

Maak de getallenlijnen af:

Tafelrooster:

Maak alle tafelsommen in het rooster.

X	1	2	3	4	5	6	7	8	9	10
1										
2										
3										
4										
5										
6										
7										
8										
9										
10										

digipuzzle.net
GAMEPIN
1311

Welke keer – som hoort bij het plaatje?

Trek een lijn naar de juiste som en vul het antwoord in.

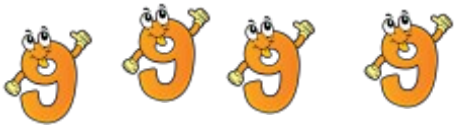		3x8 =
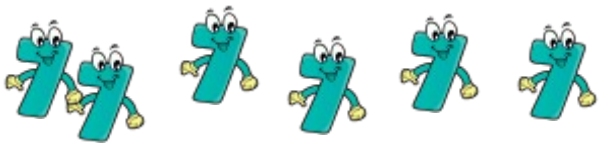		8x6 =
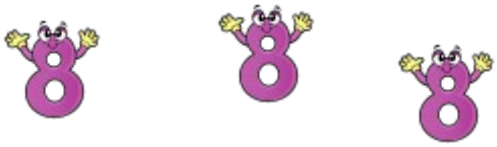		4x9 =
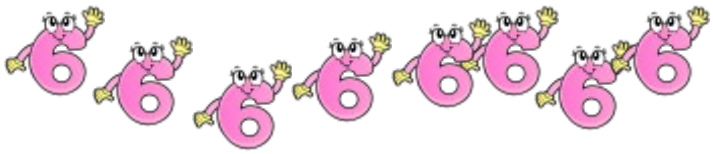		7x7 =
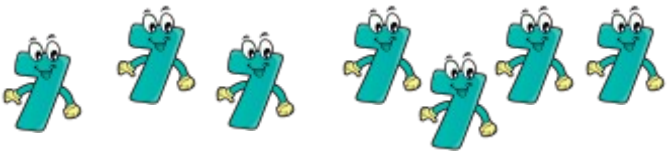		9x8 =
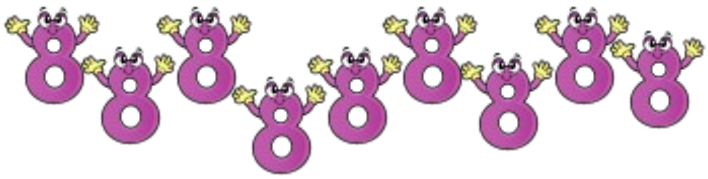		6x7 =
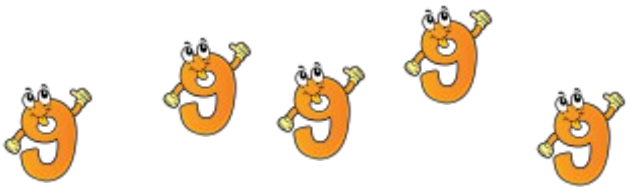		2x6 =
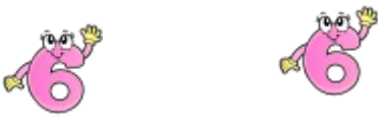		5x9 =

Tafel rijtjes

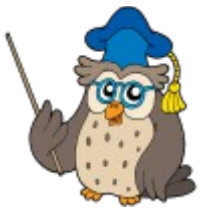

6 X 6 =
7 X 6 =
3 x 6 =
9 X 6 =
2 X 6 =
8 X 6 =

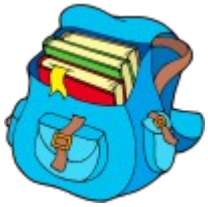

2 X 8 =
5 X 8 =
8 x 8 =
7 X 8 =
3 X 8 =
6 X 8 =

2 X 7 =
6 x 7 =
7 X 7 =
3 X 7 =
4 X 7 =
9 X 7 =

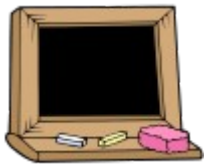

5 X 9 =
3 x 9 =
9 X 9 =
4 X 9 =
7 X 9 =
2 X 9 =

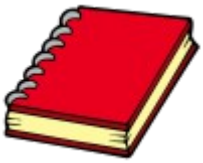

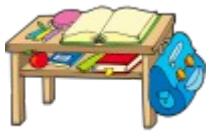

1 X 6 =
5 X 4 =
3 x 8 =
4 X 9 =
7 X 6 =
9 X 7 =

2 X 8 =
6 x 9 =
3 X 6 =
7 X 10 =
4 X 8 =
9 X 9 =

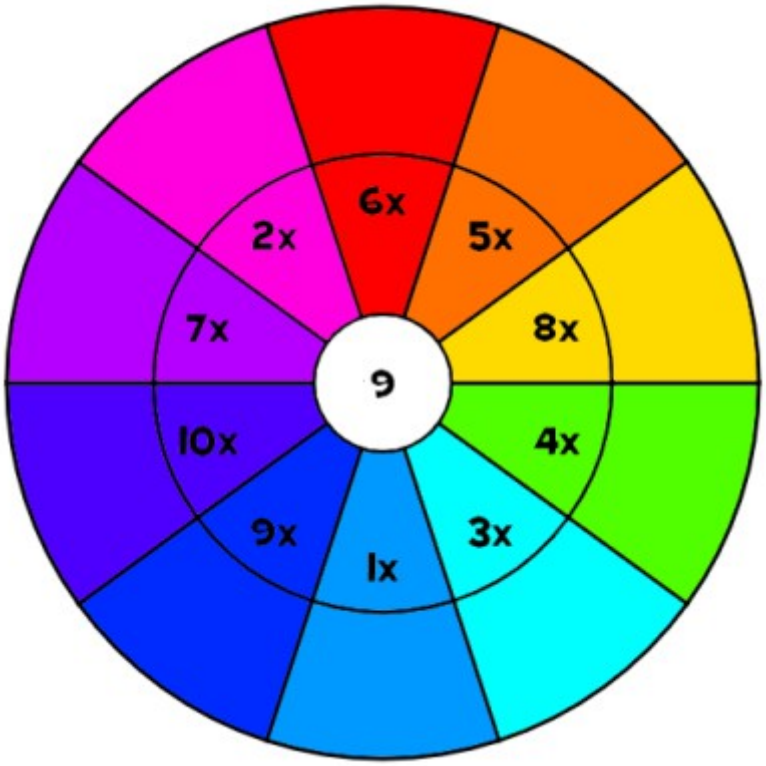

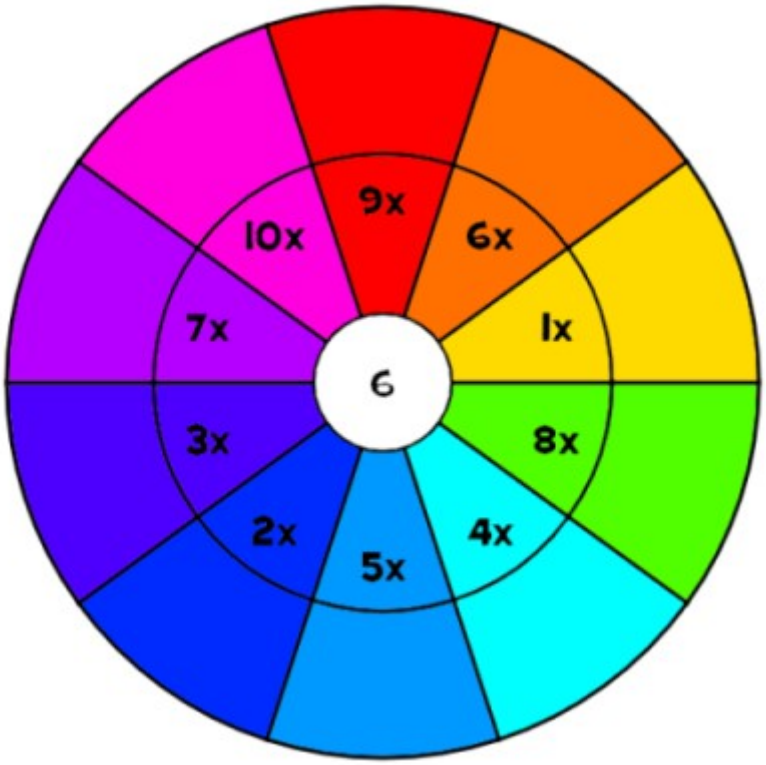

Tafel Pizza:

digipuzzle.net
GAMEPIN
7053

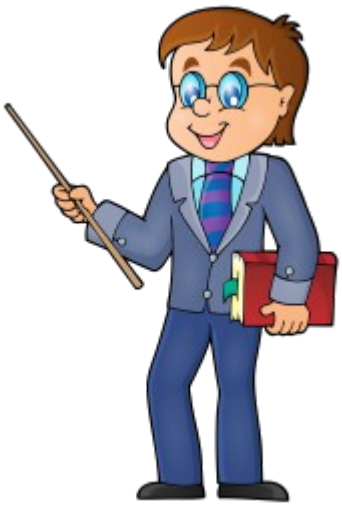

Welke getallen ontbreken:

7x ◯ =42

5x ◯ =45

8x ◯ =48

4x ◯ =24

5x ◯ =40

9x ◯ =81

8x ◯ =48

7x ◯ =65

8x ◯ =16

4x ◯ =24

4x ◯ =32

5x ◯ =45

7x ◯ =63

9x ◯ =54

3x ◯ =24

2x ◯ =20

1x ◯ =9

8x ◯ =24

5x ◯ =40

8x ◯ =56

Deelblokken:

20	:	2	=	10
:		:		:
5	:	1	=	5
=		=		=
4	:	2	=	2

	3	9
	3	
3		

	12	6
	3	
8		

digipuzzle.net
GAMEPIN
5017

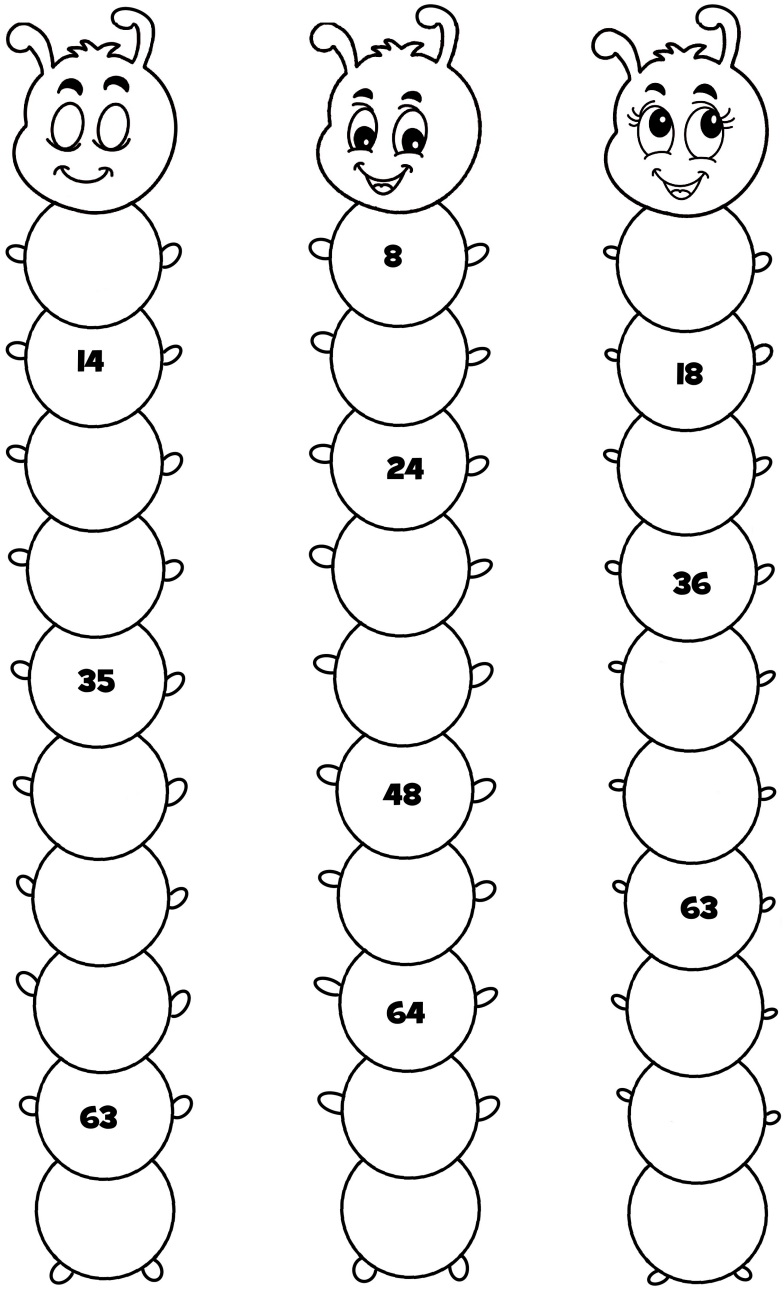

Welke getallen ontbreken er in de rupsen?

Antwoordenblad:

Tafeldoolhof:

70	14	45	62	18	63	35	42	2
29	49	62	7	28	49	43	7	36
66	21	35	56	23	18	49	56	38
11	18	16	54	51	69	21	17	37
11	17	6	57	38	64	70	28	43
38	34	29	53	16	8	66	35	56

Tafel Mozaïek:

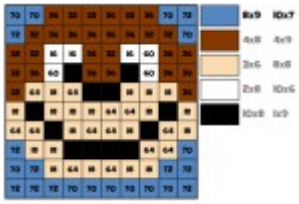